3.6 Anwendungsaufgaben

a) Nachweis geometrischer Eigenschaften

Figuren	Kennzeichen	Beschreibung mit Vektoren und Gleichungen
gleichseitiges Dreieck 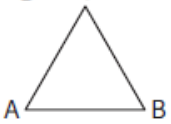	- drei gleich lange Seiten	$\lvert\overrightarrow{AB}\rvert = \lvert\overrightarrow{BC}\rvert = \lvert\overrightarrow{AC}\rvert$
gleichschenkliges Dreieck 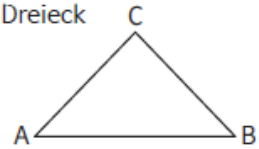		
rechtwinkliges Dreieck 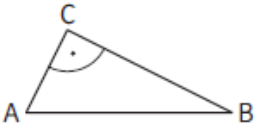		
Trapez 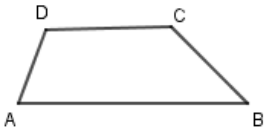		
Parallelogramm 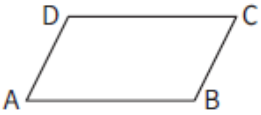		
Rechteck 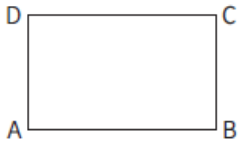		
Quadrat 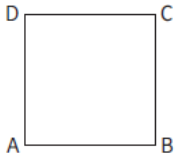		
Raute /Rhombus 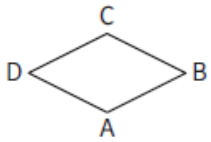		
Drache 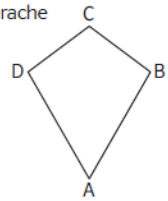		